1. Complete the calculation 2 + ... = 60

   You **must** show your workings out.

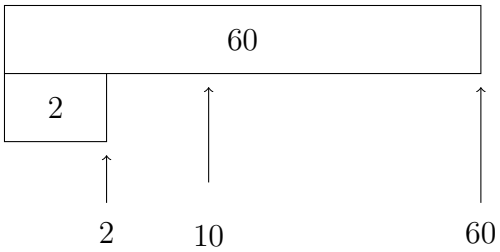

	T	O
+		
	6	0

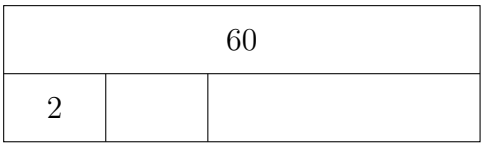

2. Complete the calculation 6 + ... = 70

   You **must** show your workings out.

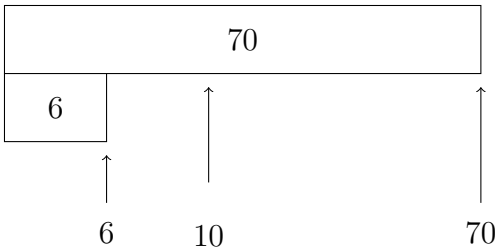

	T	O
+		
	7	0

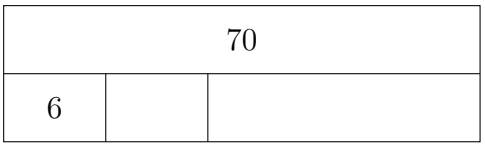

3. Complete the calculation 9 + ... = 100

   You **must** show your workings out.

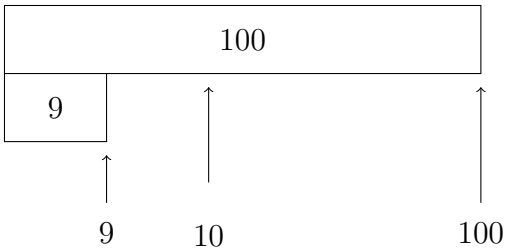

	H	T	O
+			
	1	0	0

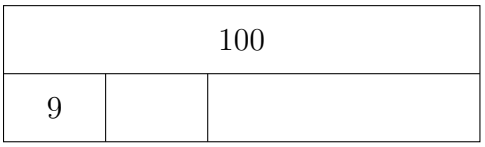

4.

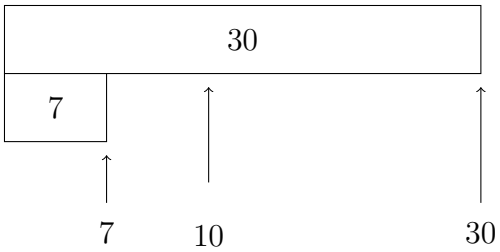

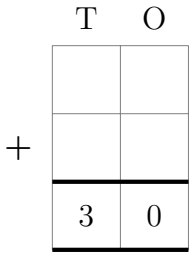

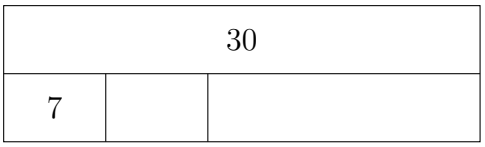

Complete the calculation 7 + ... = 30

   You **must** show your workings out.

Answers

1. 58
2. 64
3. 91
4. 23