1.

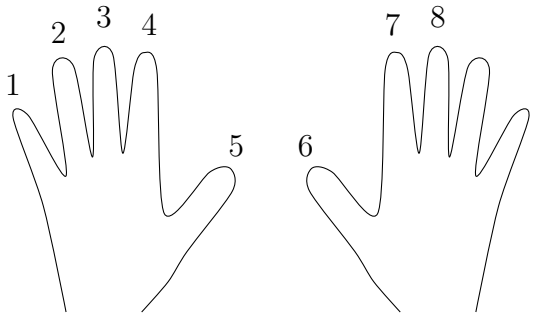

Some people like to use their fingers and thumbs to work out the 10 bonds.

Complete $8 + \ldots = 10$

2.

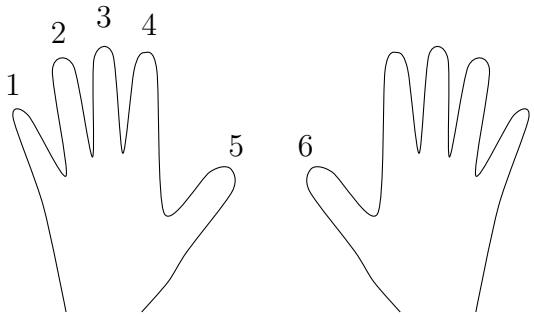

Some people like to use their fingers and thumbs to work out the 10 bonds.

Complete $6 + \ldots = 10$

3.

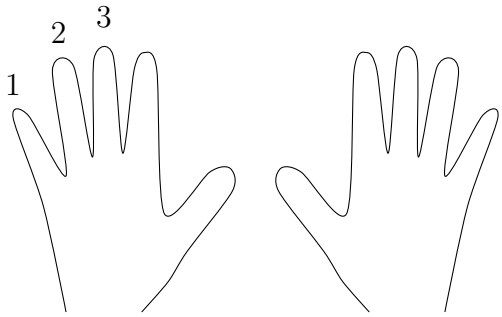

Some people like to use their fingers and thumbs to work out the 10 bonds.

Complete $3 + \ldots = 10$

4.

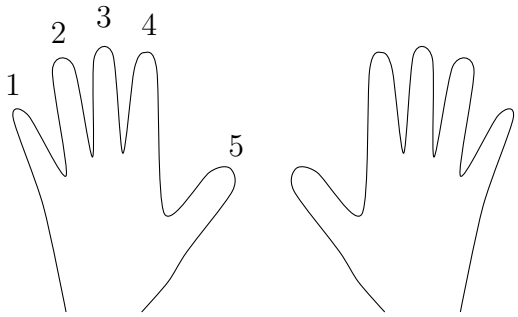

Some people like to use their fingers and thumbs to work out the 10 bonds.

Complete $5 + \ldots = 10$

5.

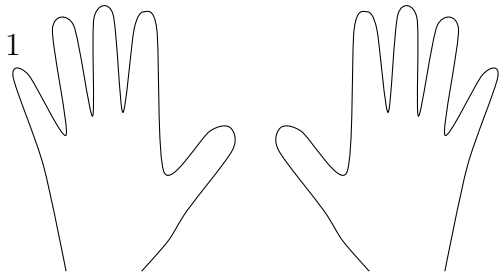

Some people like to use their fingers and thumbs to work out the 10 bonds.

Complete $1 + \ldots = 10$

Answers

1. 2
2. 4
3. 7
4. 5
5. 9