1.

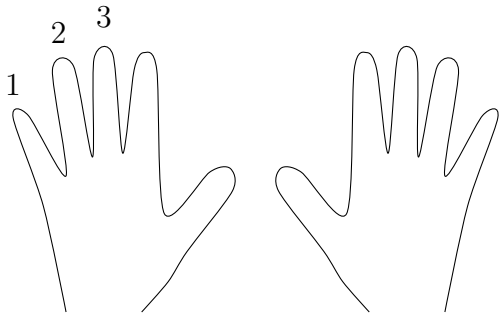

Some people like to use their fingers and thumbs to work out the 10 bonds.

   Complete $3 + \ldots = 10$

2. Complete $4 + \ldots = 10$

3. Solve means "find the secret number"

   Solve $5 + \heartsuit = 10$

   $\heartsuit =$ .....

4. Solve means "find the secret number"

   Solve $\bigstar + 9 = 10$

   $\bigstar =$ .....

5. Solve $2 + \blacksquare = 10$

   $\blacksquare =$ .....

6. not written yet

7. not written yet

8.

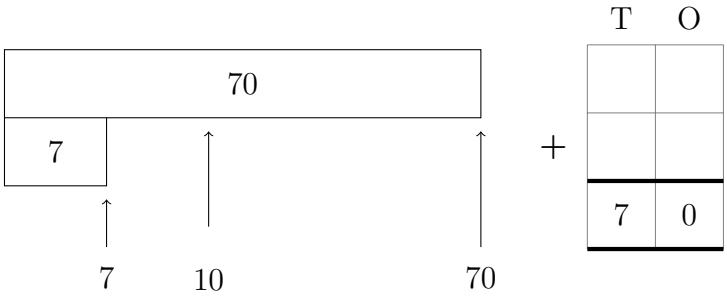

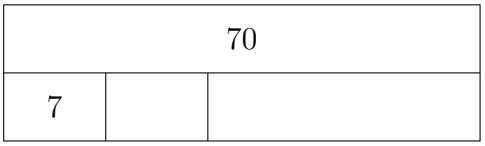

Complete the calculation $7 +$ ..... $= 70$

   You **must** show your workings out.

9. Complete the calculation $9 +$ ..... $= 50$