1.

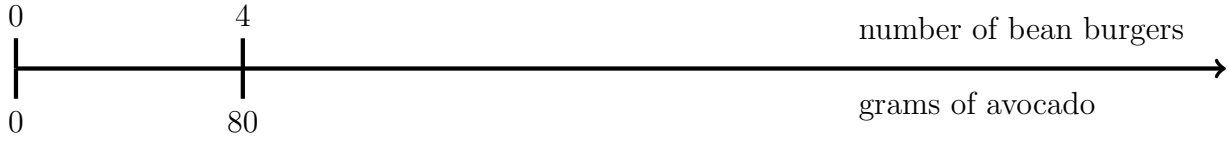

Here is the list of ingredients for making 4 bean burgers.

Bean Burgers

Ingredients to make 4 burgers

80	g	of avocado
100	g	of oats
60	g	of water
200	g	of cannellini beans
40	g	of pickled beetroot

Emilia wants to make 8 bean burgers

Work out how many grams of avocado she should use.

You may use this proportional pairs line.

..... grams

2.

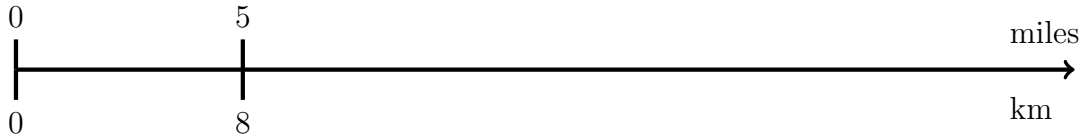

A train travels 50 miles between two stations.

What is the distance between these stations in kilometres?

Use 8 kilometres equals 5 miles.

You may use this proportional line.

..... km

3. Make these equivalent fractions correct.

Hint: work out the easiest scale factor.

$$\times \ldots \quad \frac{3}{4} = \frac{6}{\square} \quad \times \ldots$$

Turn over for more questions and answers.

4. Here are two similar right-angled triangles. {F.Y.I. the length of their sides are proportional, so they look the same as each other but as if they were further away or closer.}

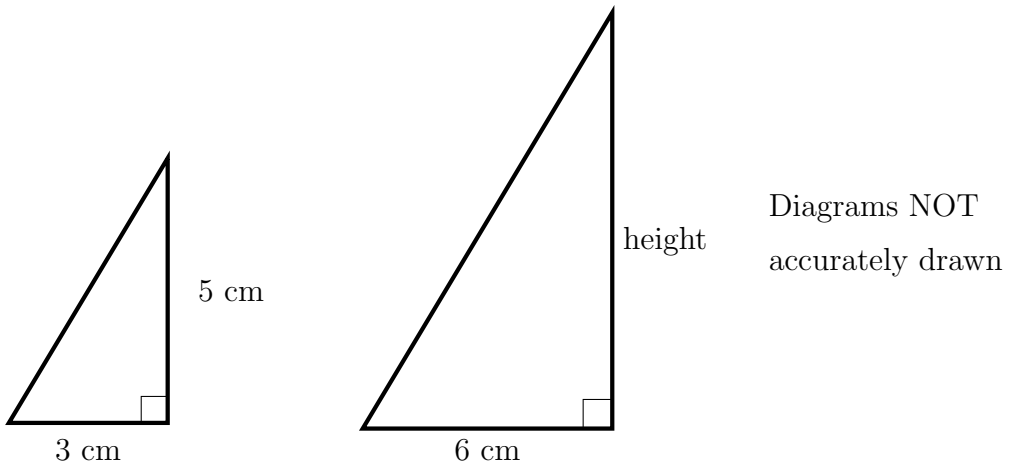

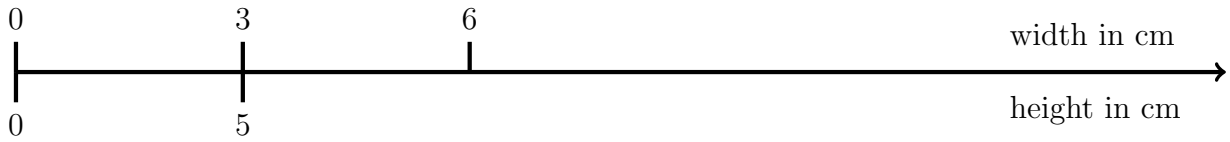

Work out the height, in centimetres, of the larger triangle.

You may use this proportional line.

. . . . . cm

5. Here are two similar rectangles. {F.Y.I. the length of their sides are proportional, so they look the same as each other but as if they were further away or closer.}

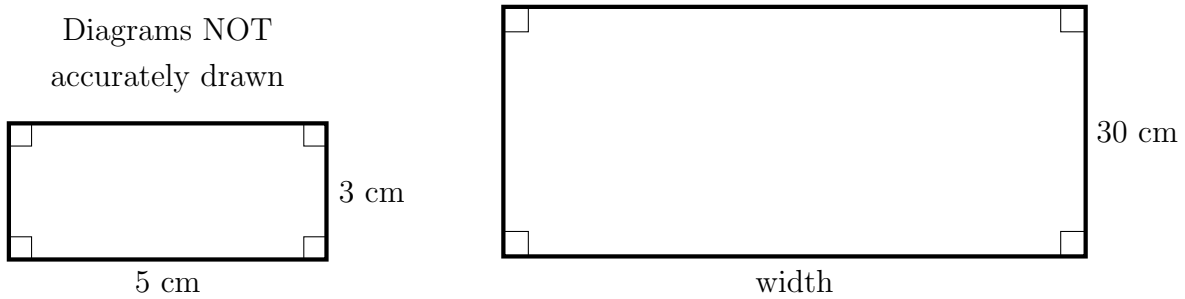

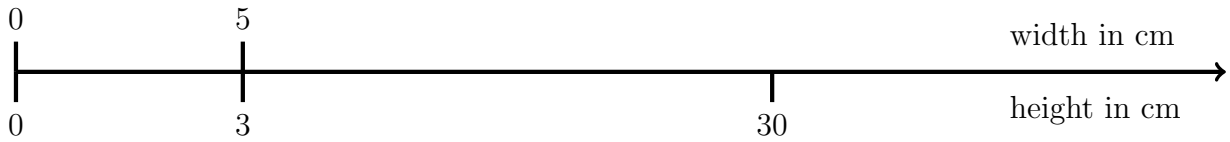

Work out the width, in centimetres, of the larger rectangle.

You may use this proportional line.

. . . . . cm

Answers: Q1: 160 Q2: 80 Q3: 8 Q4: 10 Q5: 50