1.

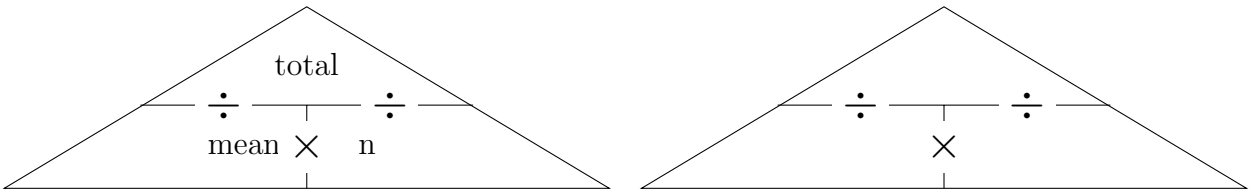

Here are two proportional formula triangles

Calculate the total of the ages, in years, of 10 people at a party

mean = 7 years

n, the number of people = 10

..... years

2.

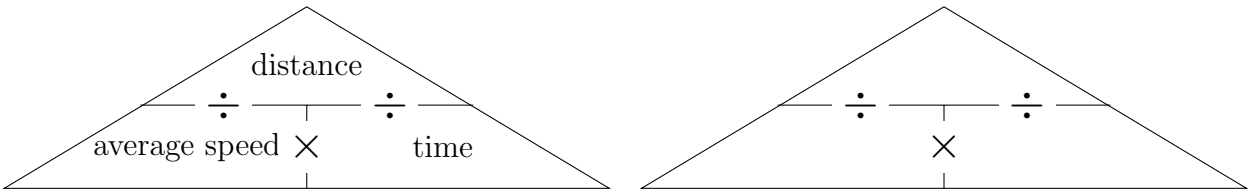

Here are two proportional formula triangles

Calculate the distance travelled by a high speed train

average speed = 250 kmph

time = 4 hours

..... km

3.

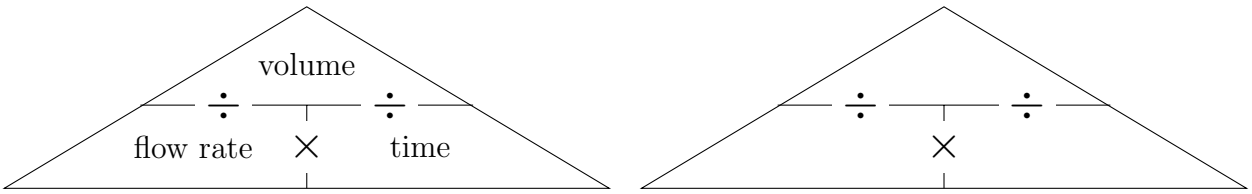

Here are two proportional formula triangles

Calculate the volume of water flowing under a bridge when

flow rate = 45 m^3/s

time = 10 seconds

..... m^3

4.

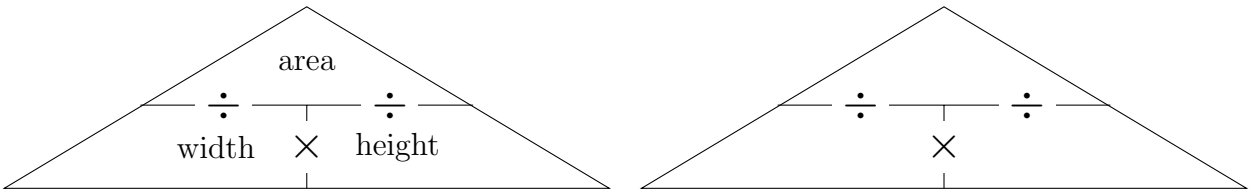

Here are two proportional formula triangles

Calculate the area of of a rectangular corridor wall when

width = 20 m

height = 2 m

..... m^2

Answers

1. 70 years
2. 1000 km
3. 45 m^3
4. 40 m^2