1.

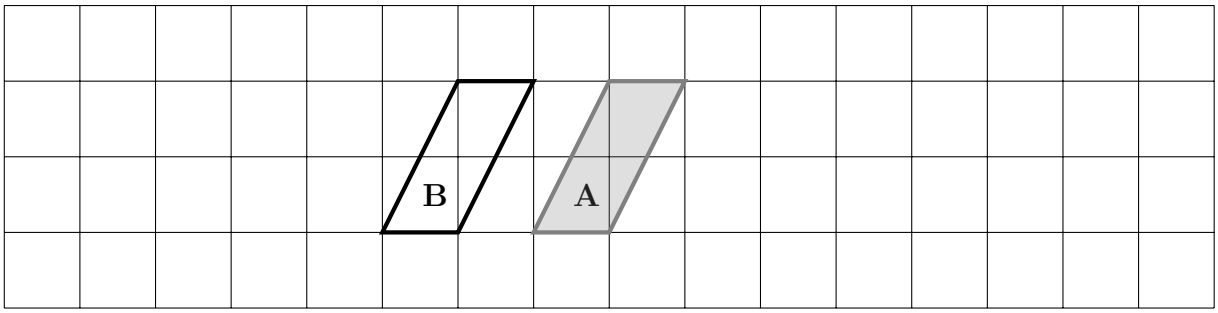

Complete this sentence: The transformation that maps

   shape A onto **shape B** is **translate** ..... squares to the left. {**FYI** translate means slide}

2.

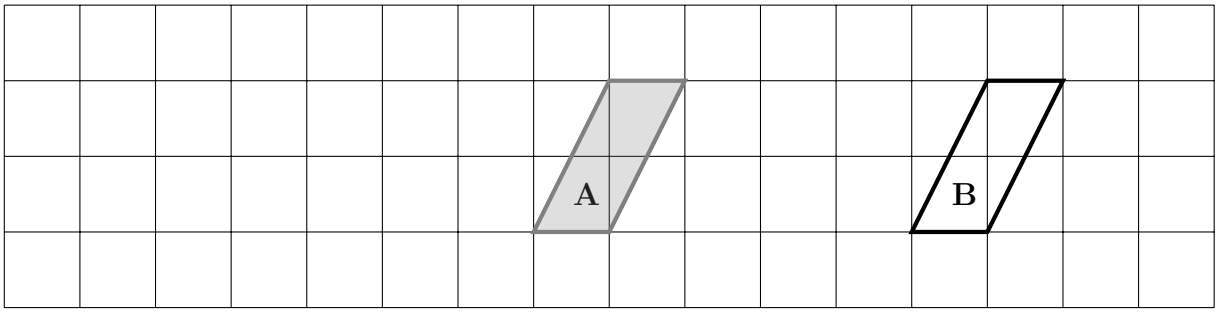

Complete this sentence: The transformation that maps shape A onto **shape B** is **translate** ..... squares to the right. {**FYI** translate means slide}

3.

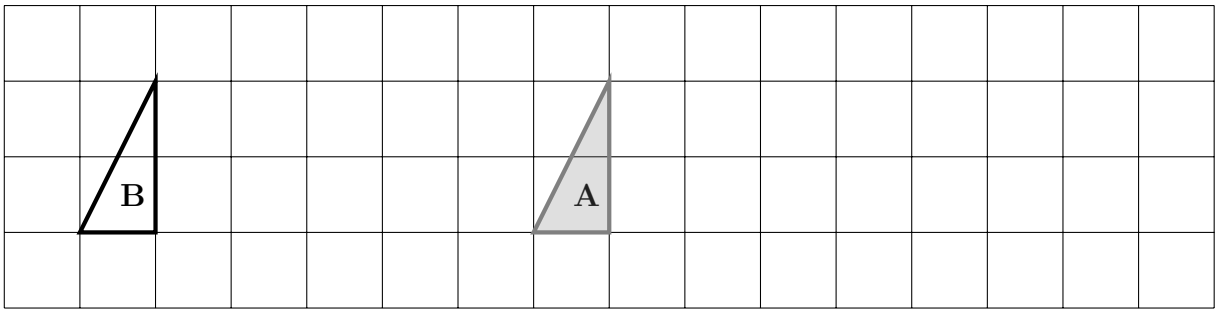

Complete this sentence: The transformation that maps shape A onto **shape B** is **translate** ..... squares to the left. {**FYI** translate means slide}

4.

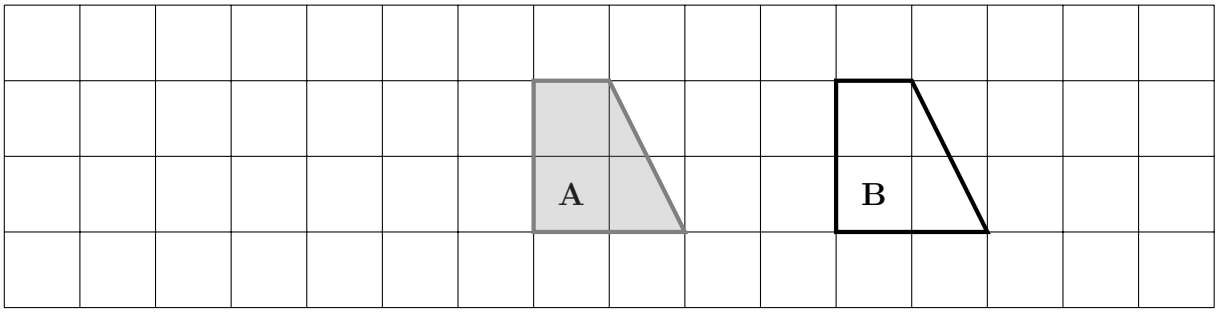

Complete this sentence: The transformation that maps shape A onto **shape B** is **translate** ..... squares to the right. {**FYI** translate means slide}

Answers

1. 2
2. 5
3. 6
4. 4