1.

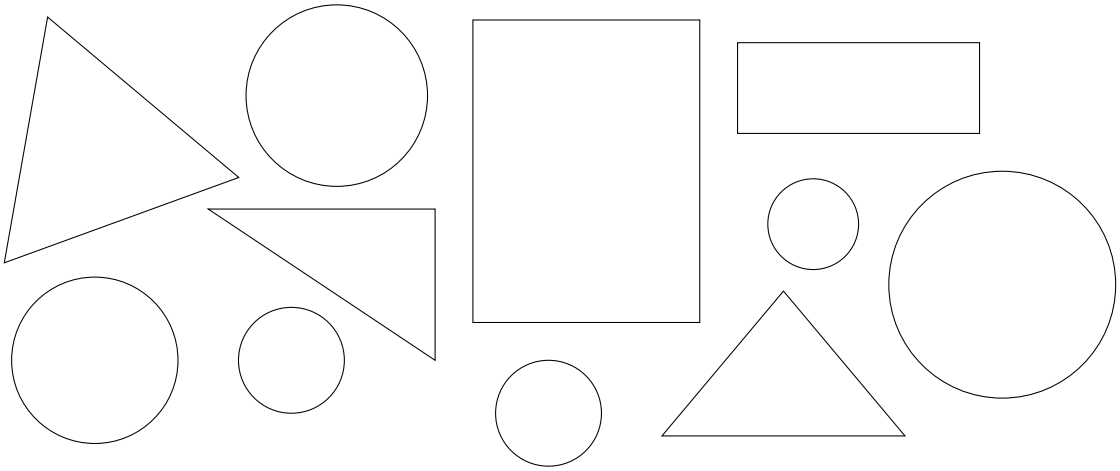

Write down the number of triangles drawn.

1. .....

2.

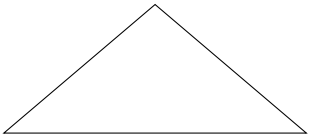

Write down the name of this shape.

2. .....

2D (3) Q1: 3, Q2: triangle, Q3: the 4th picture, Q5: 6

1.

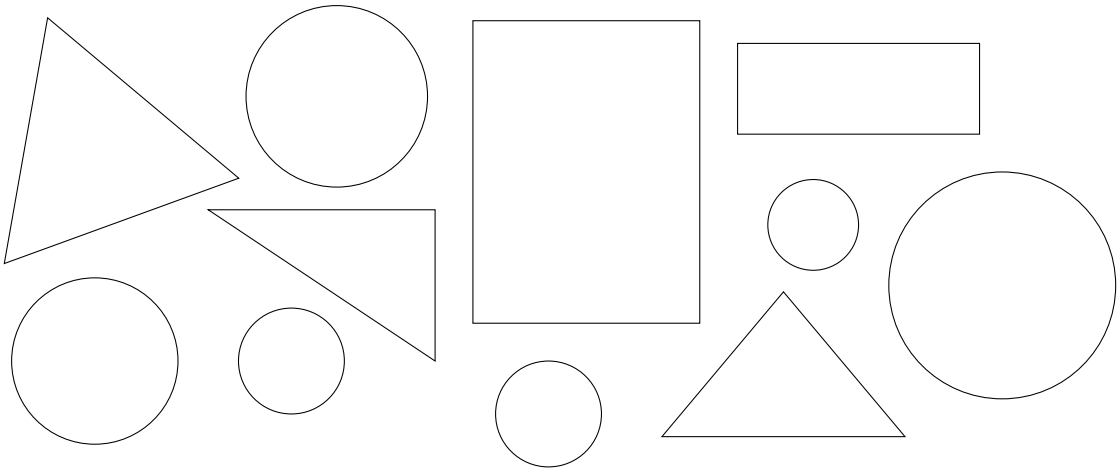

Write down the number of triangles drawn.

1. .....

2.

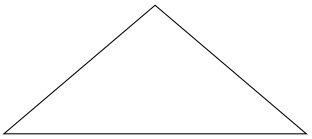

Write down the name of this shape.

2. .....

3.

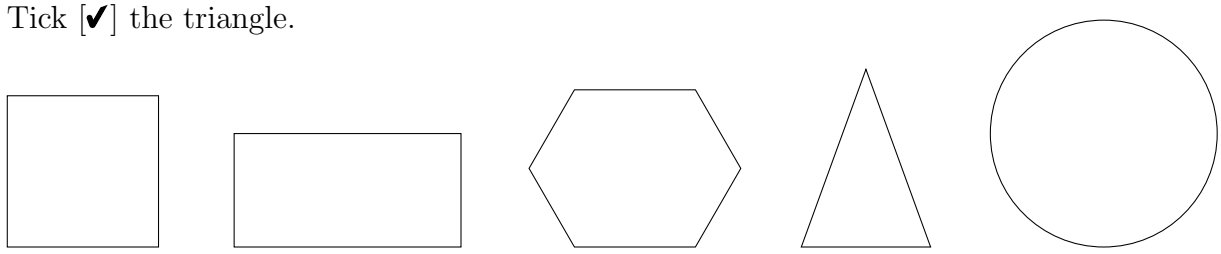

Tick [✔] the triangle.

[ ] [ ] [ ] [ ] [ ]

4. Draw a triangle.

5.

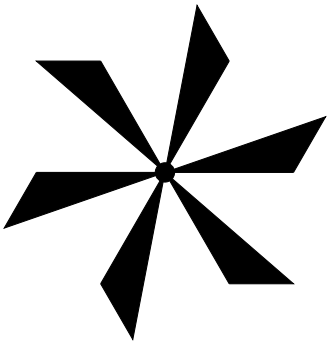

How many triangles in this pattern?

.....

3.

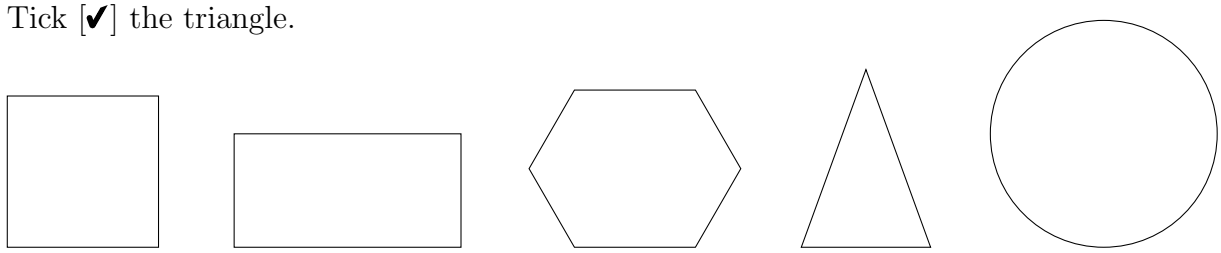

Tick [✔] the triangle.

[ ] [ ] [ ] [ ] [ ]

4. Draw a triangle.

5.

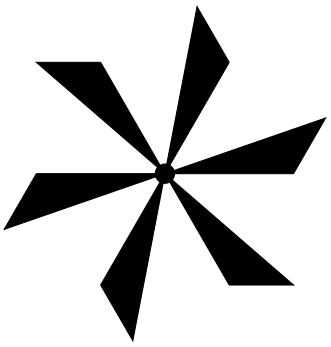

How many triangles in this pattern?

.....