Complete the digital clock and draw the hands on the clock face

Time in words	Digital clock	Clock face
(a) Half past seven		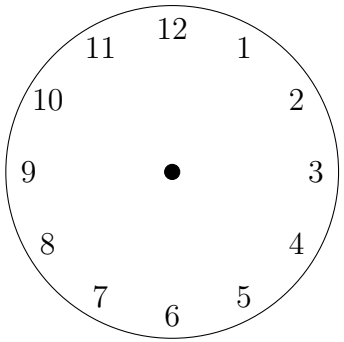
(b) Quarter past six		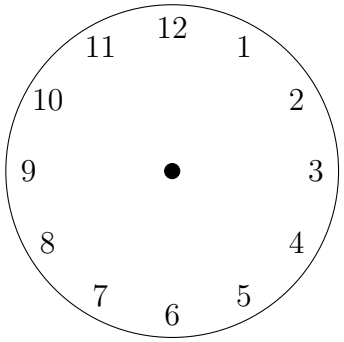
(c) Half past eight		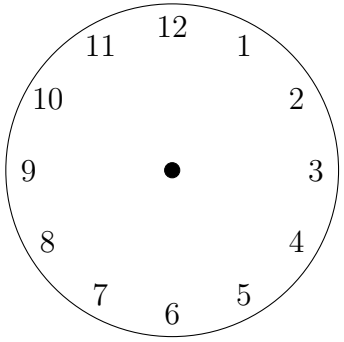

timeRead(8) practise-learn

Complete the digital clock and draw the hands on the clock face

Time in words	Digital clock	Clock face
(a) Half past seven		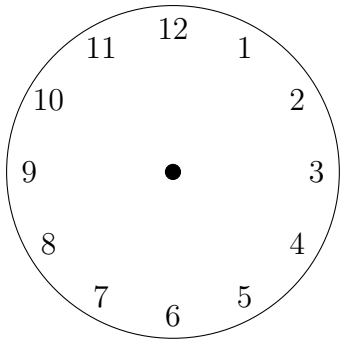
(b) Quarter past six		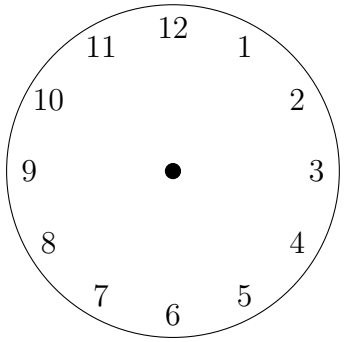
(c) Half past eight		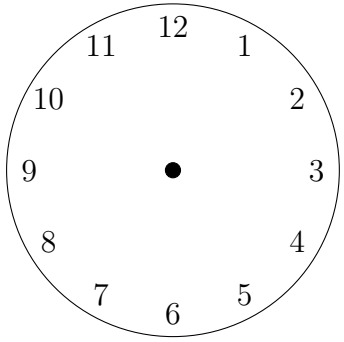

Complete the digital clock and draw the hands on the clock face

Time in words	Digital clock	Clock face
(d) Quarter past nine		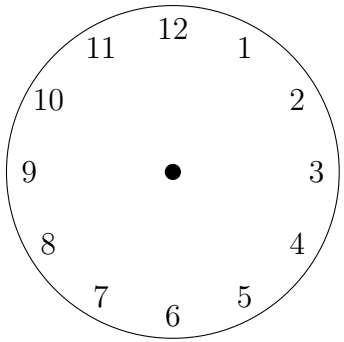
(e)Half past twelve		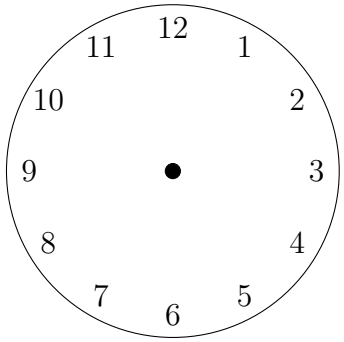
(f) Quarter past five		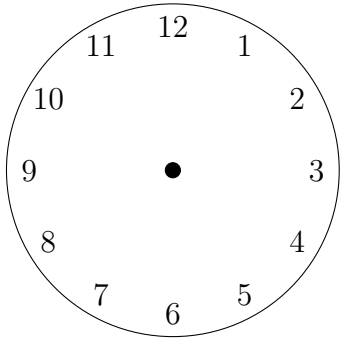

timeRead(8) practise-learn

Complete the digital clock and draw the hands on the clock face

Time in words	Digital clock	Clock face
(d) Quarter past nine		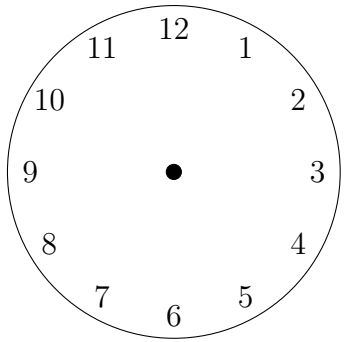
(e)Half past twelve		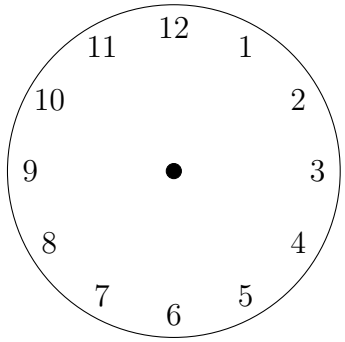
(f) Quarter past five		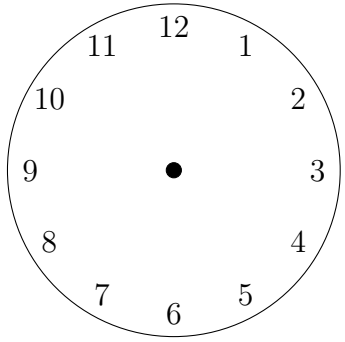