1. Here are some road signs which were put up correctly...

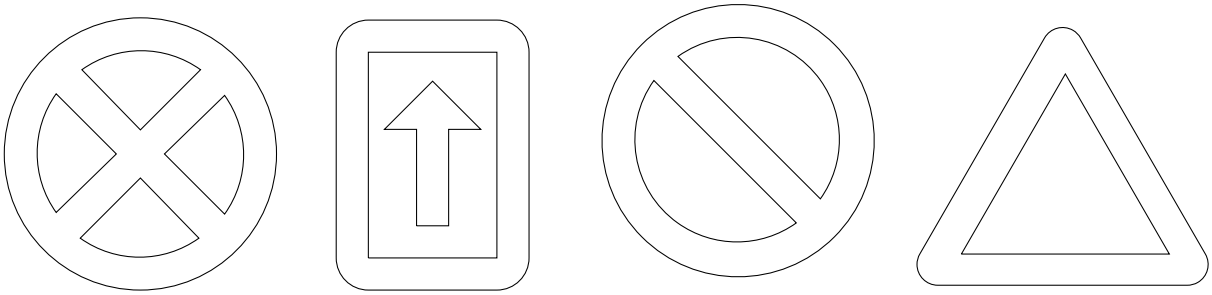

and some road signs which were put up incorrectly.

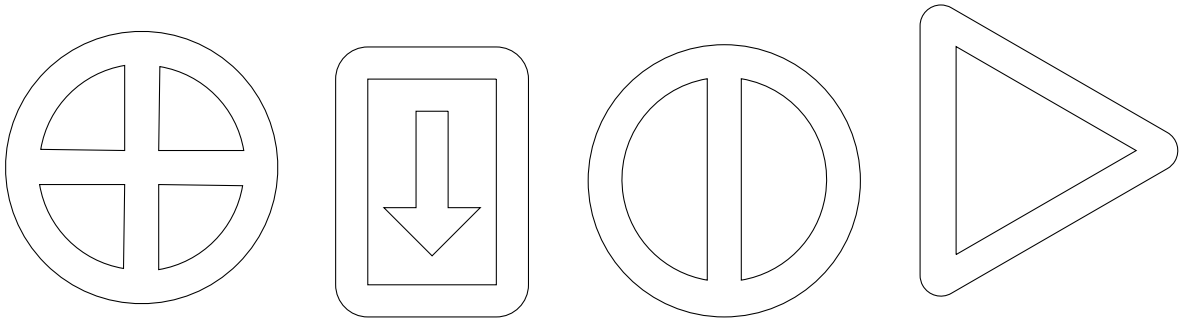

Draw on all the lines of symmetry.

---

reflect(5) Answers

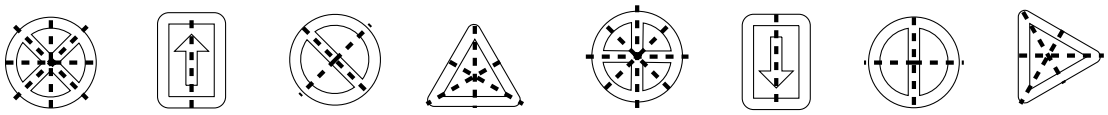

---

1. Here are some road signs which were put up correctly...

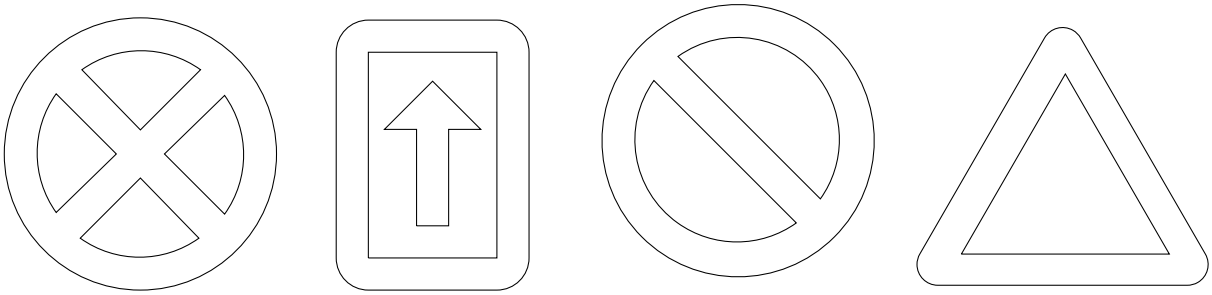

and some road signs which were put up incorrectly.

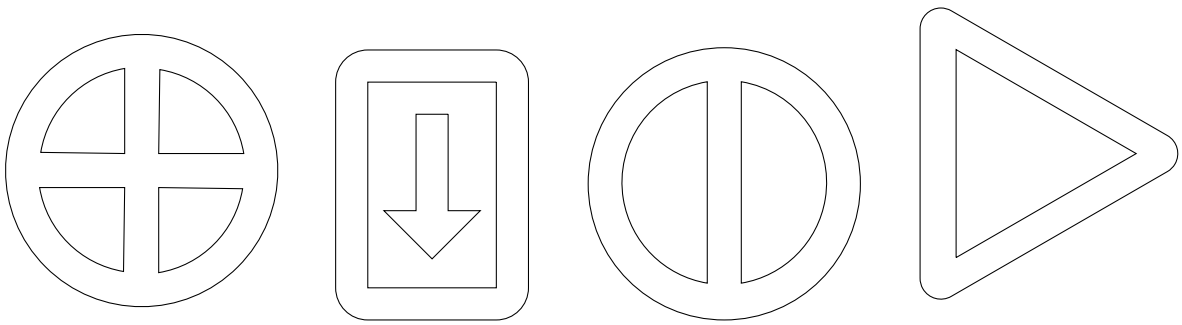

Draw on all the lines of symmetry.

2. (i) For each shape, draw on **all** the lines of symmetry.

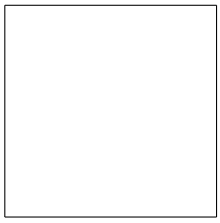

... lines of symmetry

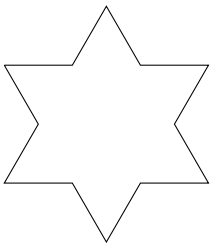

... lines of symmetry

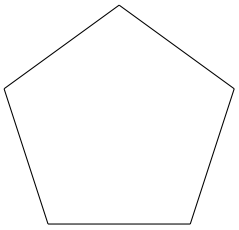

... lines of symmetry

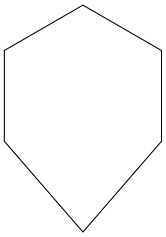

... lines of symmetry

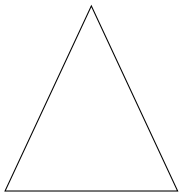

... lines of symmetry

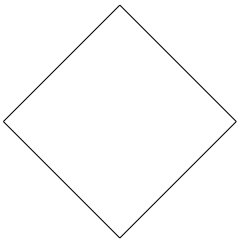

... lines of symmetry

(ii) Write down the number of lines of symmetry below each shape.

Answers top row: 4, 6, 5 bottom row: 1, 1, 4

2. (i) For each shape, draw on **all** the lines of symmetry.

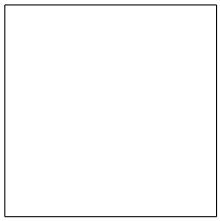

... lines of symmetry

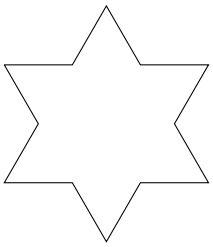

... lines of symmetry

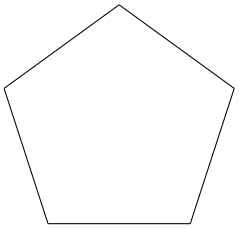

... lines of symmetry

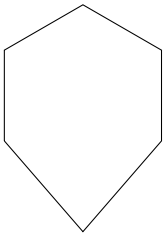

... lines of symmetry

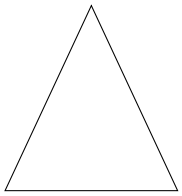

... lines of symmetry

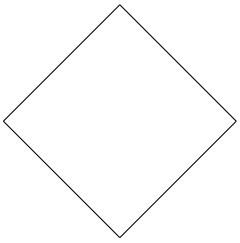

... lines of symmetry

(ii) Write down the number of lines of symmetry below each shape.